Ordering Angles

Aim: I can order angles.

Order these angles from smallest to largest.

1. a)

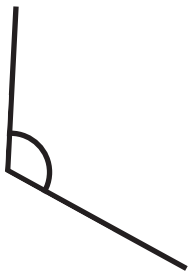

b)

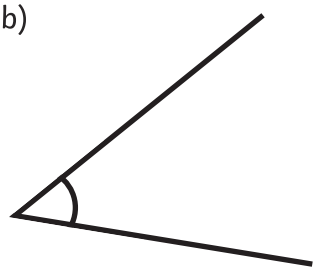

c)

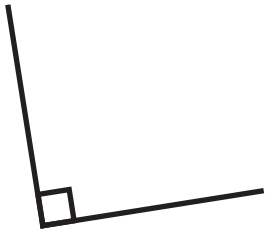

2. a)

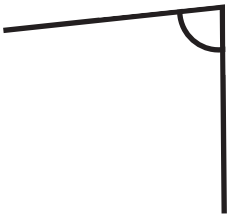

b)

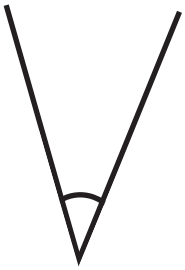

c)

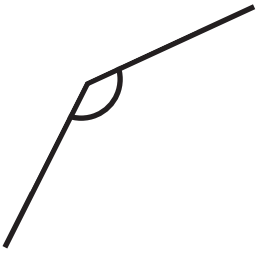

3. a)

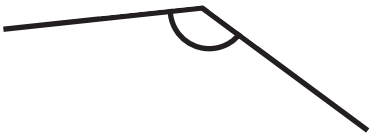

b)

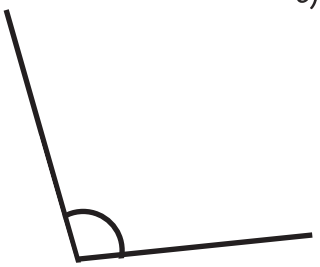

c)

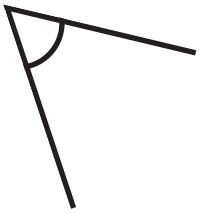

4. a)

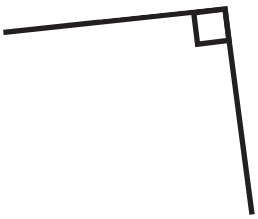

b)

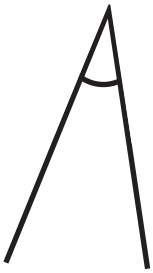

c)

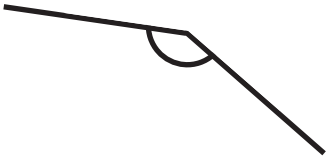

twinkl.co.uk

5. a)

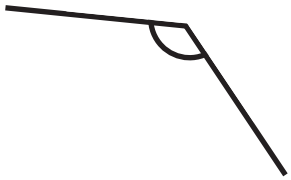

b)

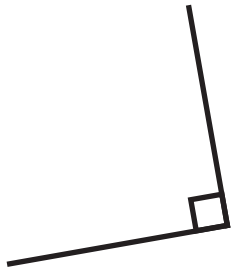

c)

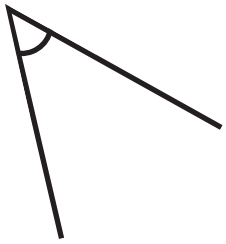

6. a)

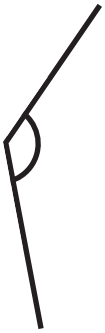

b)

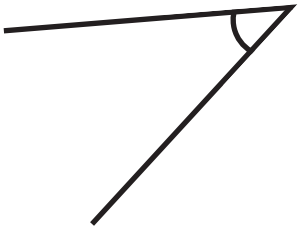

c)

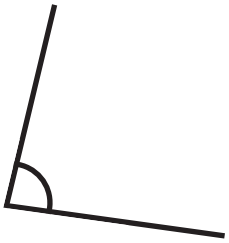

7. a)

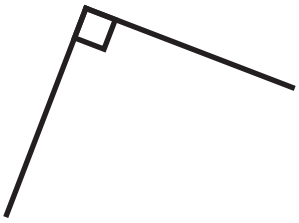

b)

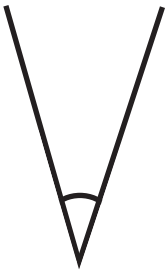

c)

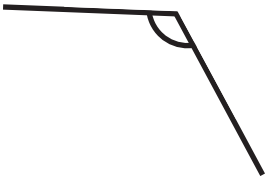

8. a)

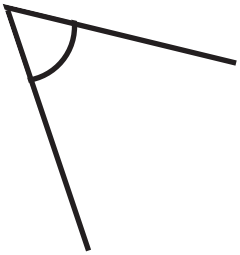

b)

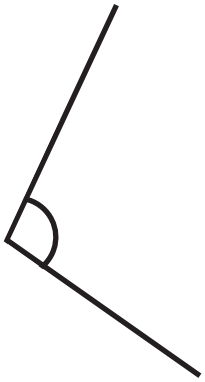

c)

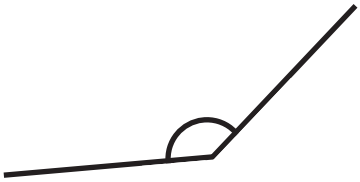

twinkl.co.uk

9. a)

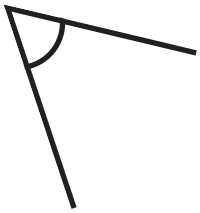

b)

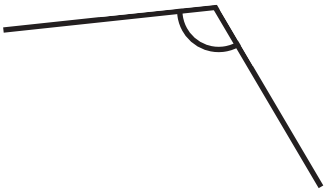

c)

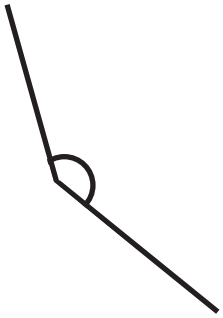

10. a)

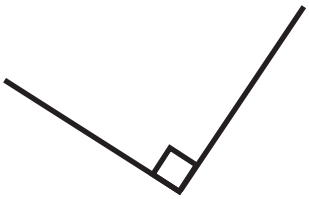

b)

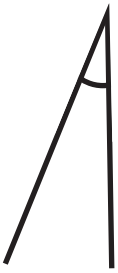

c)

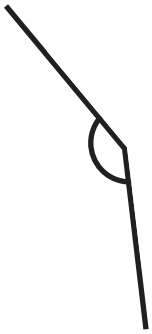

Challenge

Draw three angles in order of size from smallest to largest.

twinkl.co.uk